Dividing Unit Fractions with a Numberline

Name:

Use the numberline to solve each problem. The first is marked for you.

1)

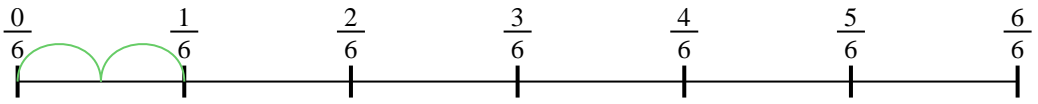

$\frac{1}{6} \div 2$

2)

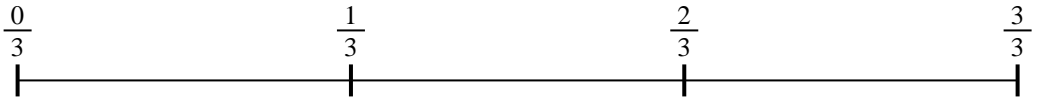

$\frac{1}{3} \div 5$

3)

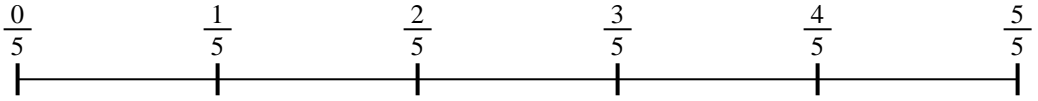

$\frac{1}{5} \div 3$

4)

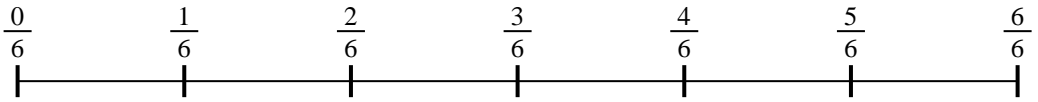

$\frac{1}{6} \div 6$

5)

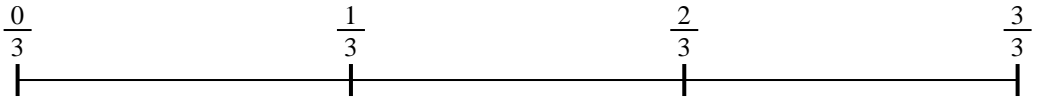

$\frac{1}{3} \div 4$

6)

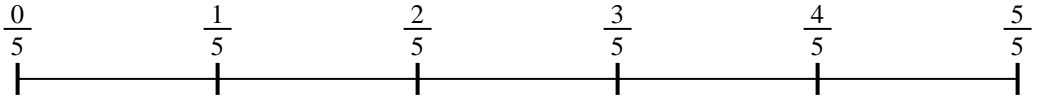

$\frac{1}{5} \div 2$

7)

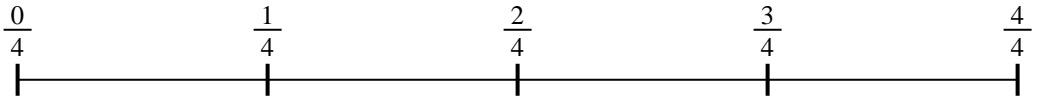

$\frac{1}{4} \div 4$

8)

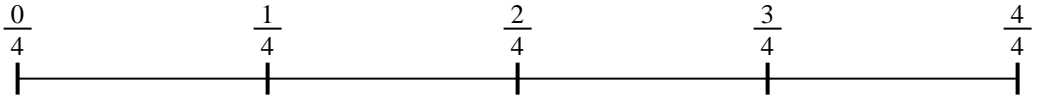

$\frac{1}{4} \div 3$

9)

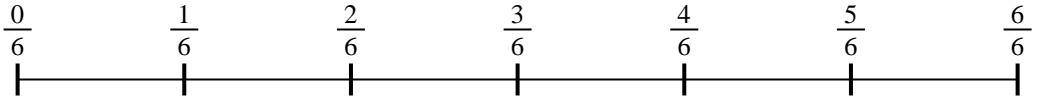

$\frac{1}{6} \div 5$

Answers

1. _____
2. _____
3. _____
4. _____
5. _____
6. _____
7. _____
8. _____
9. _____

1-9	89	78	67	56	44	33	22	11	0

Dividing Unit Fractions with a Numberline

Name: **Answer Key**

Use the numberline to solve each problem. The first is marked for you.

1)

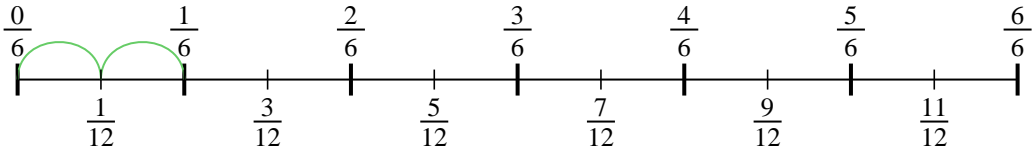

$\frac{1}{6} \div 2$

2)

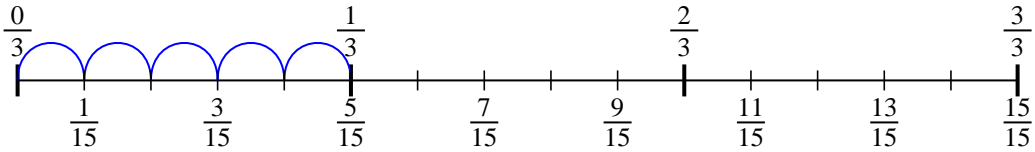

$\frac{1}{3} \div 5$

3)

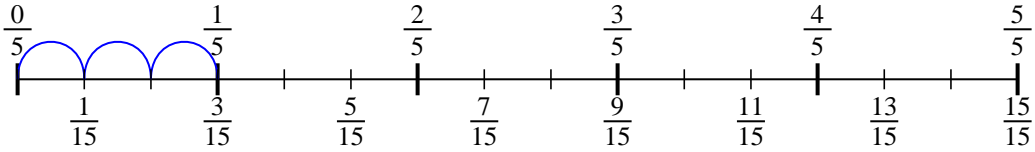

$\frac{1}{5} \div 3$

4)

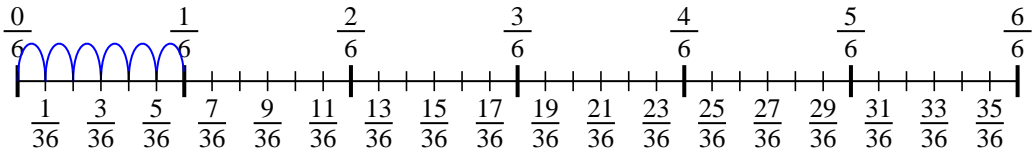

$\frac{1}{6} \div 6$

5)

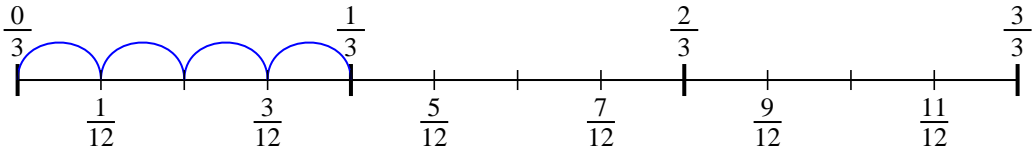

$\frac{1}{3} \div 4$

6)

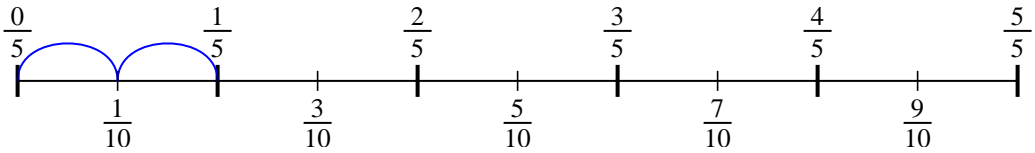

$\frac{1}{5} \div 2$

7)

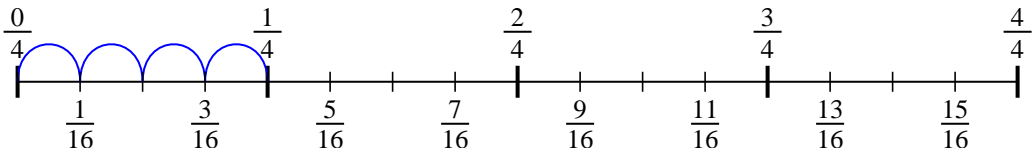

$\frac{1}{4} \div 4$

8)

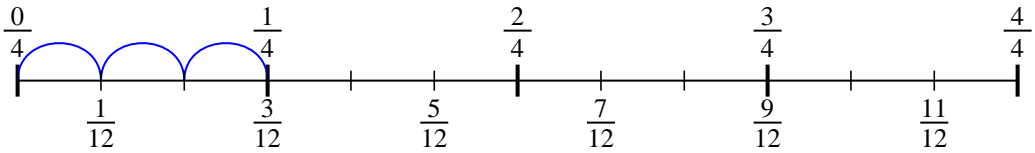

$\frac{1}{4} \div 3$

9)

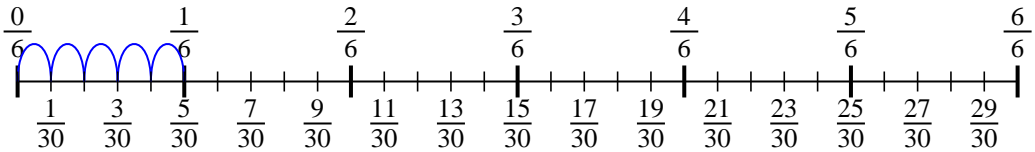

$\frac{1}{6} \div 5$

Answers

1. $\frac{1}{12}$
2. $\frac{1}{15}$
3. $\frac{1}{15}$
4. $\frac{1}{36}$
5. $\frac{1}{12}$
6. $\frac{1}{10}$
7. $\frac{1}{16}$
8. $\frac{1}{12}$
9. $\frac{1}{30}$

1-9	89	78	67	56	44	33	22	11	0

Dividing Unit Fractions with a Numberline Name:

Use the numberline to solve each problem. The first is marked for you.

$1/36$	$1/12$	$1/30$	$1/12$
$1/15$	$1/10$	$1/12$	$1/16$
$1/15$			

1)

2)

3)

4)

5)

6)

7)

8)

9)

Answers

1. _____
2. _____
3. _____
4. _____
5. _____
6. _____
7. _____
8. _____
9. _____

1-9	89	78	67	56	44	33	22	11	0